UNIVERSITY OF CAMBRIDGE INTERNATIONAL EXAMINATIONS
International General Certificate of Secondary Education

GEOGRAPHY **0460/01**

Paper 1

October/November 2005

1 hour 45 minutes

INSERT

READ THESE INSTRUCTIONS FIRST

This insert contains Photograph A for Question 4 and Figures 10A and 10B for Question 6.

This document consists of **3** printed pages and **1** blank page.

SPA (DR) S84485/4
© UCLES 2005

UNIVERSITY of CAMBRIDGE
International Examinations

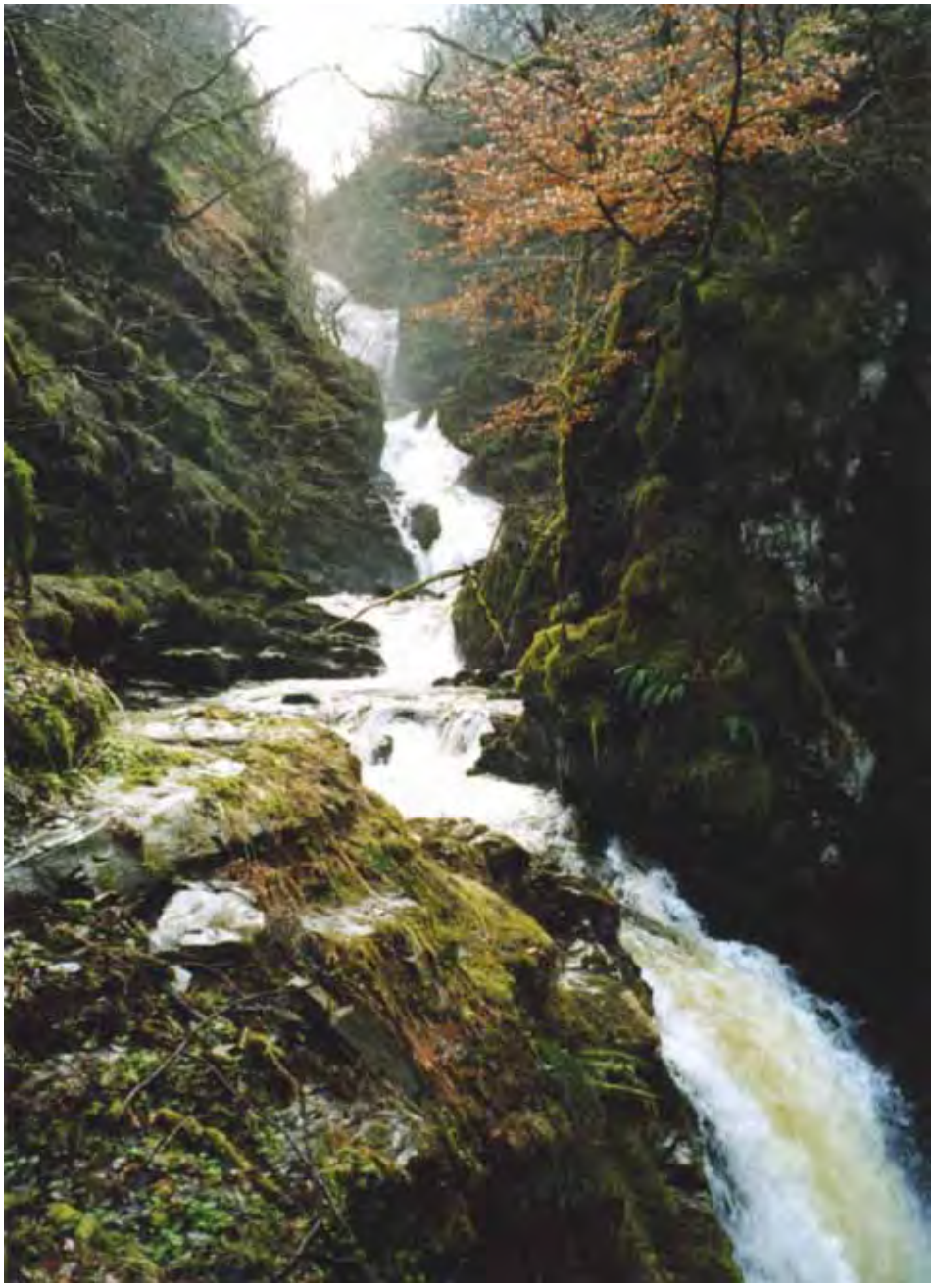

Photograph A for Question 4

© UCLES 2005

Fig. 10A for Question 6

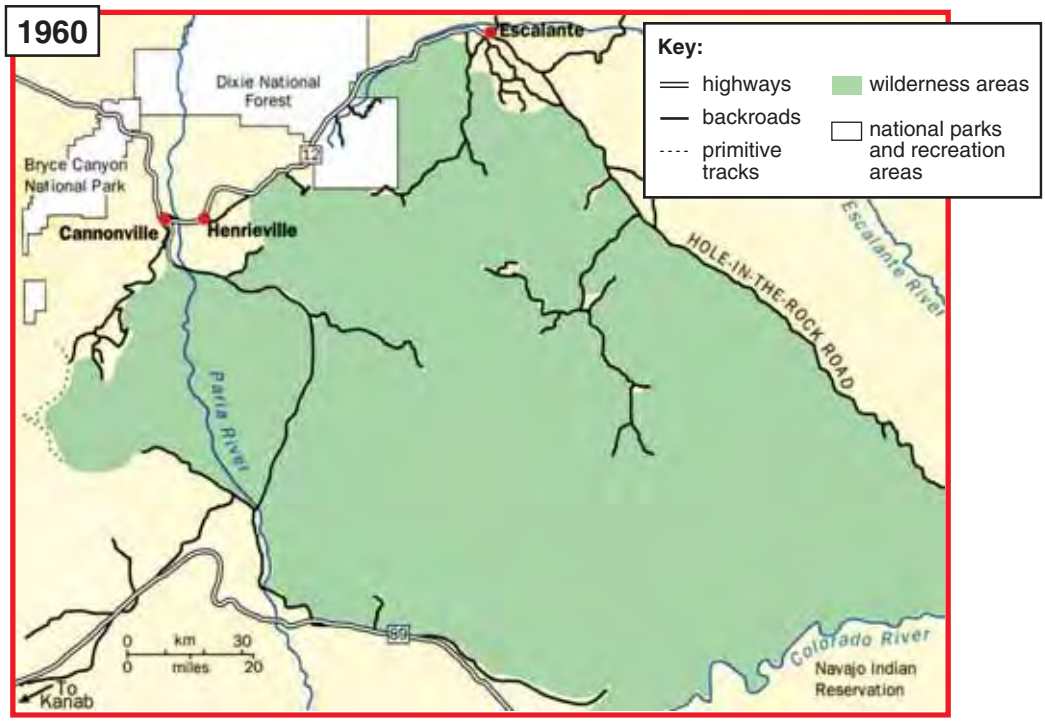

Fig. 10B for Question 6

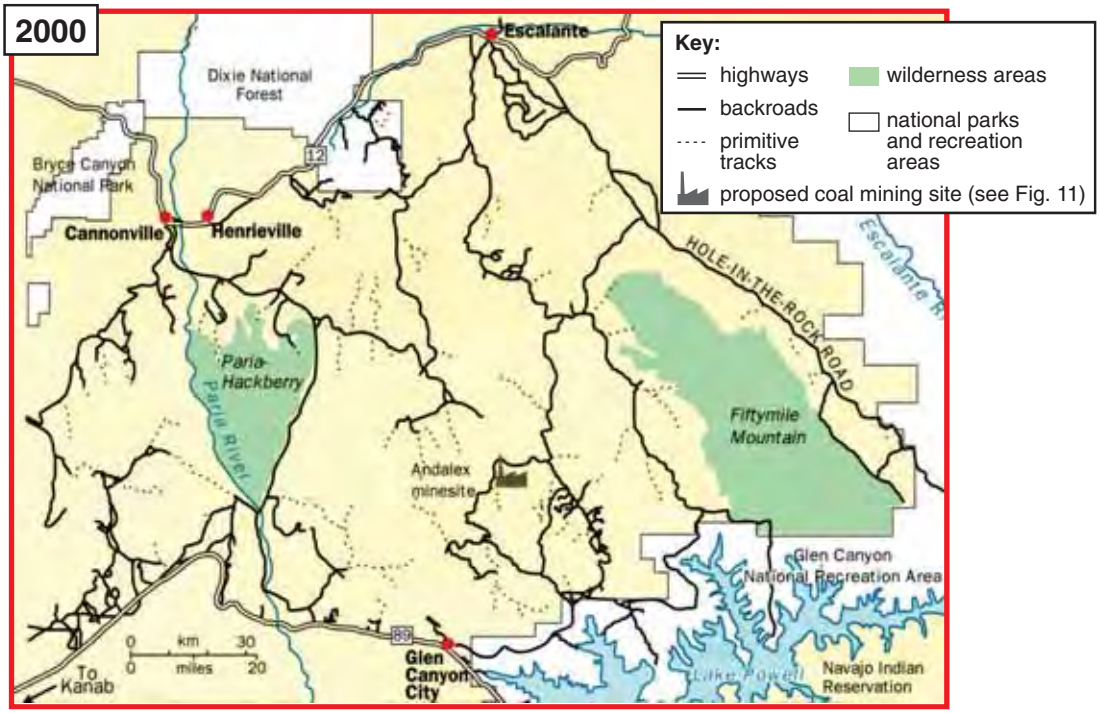

BLANK PAGE

University of Cambridge International Examinations is part of the University of Cambridge Local Examinations Syndicate (UCLES), which is itself a department of the University of Cambridge.